OCR
Oxford Cambridge and RSA

Accredited

GCSE (9–1) Geography A (Geographical Themes)

J383/02 The World Around Us

Sample Resource Booklet

Time allowed: 1 hour

INFORMATION FOR CANDIDATES

- The questions tell you which resources you need to use.
- This document consists of **8** pages. Any blank pages are indicated.

INSTRUCTION TO EXAMS OFFICER/INVIGILATOR

- Do not send this Resource Booklet for marking, it should be retained in the centre or recycled. Please contact OCR Copyright should you wish to re-use this document.

CONTENTS OF RESOURCE BOOKLET

- Fig. 1 – Part of a polar marine ecosystem
- Fig. 2 – Human Development Index (HDI) scores for countries of the world
- Fig. 3 – Predicted urban population change from 2000 to 2050
- Fig. 4 – A line graph showing climate changes between the years 1000 and 1900
- Fig. 5 – An Artist's impression of global warming
- Fig. 6 – Consequences of climate change

SPECIMEN

PMT

BLANK PAGE

SPECIMEN

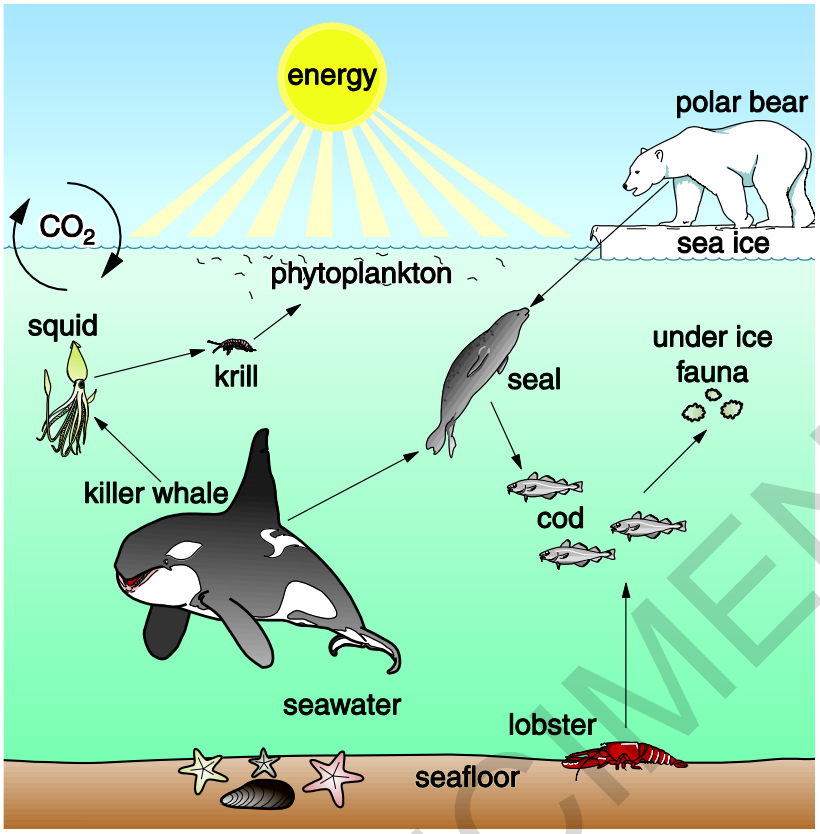

Fig. 1 – Part of a polar marine ecosystem

SPECIMEN

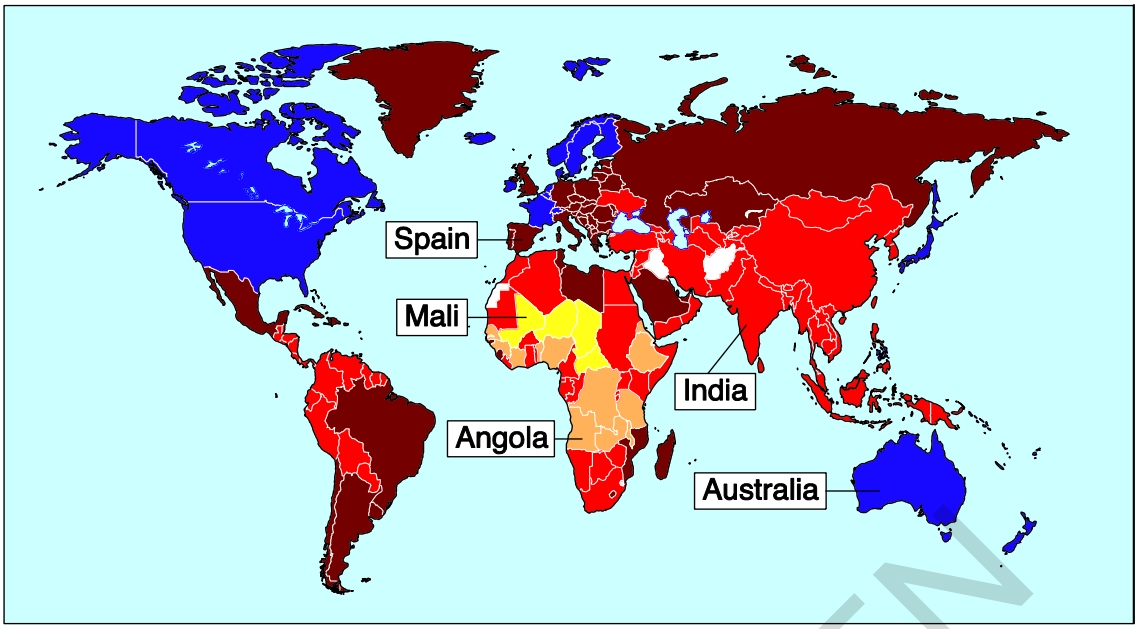

Fig. 2 – Human Development Index (HDI) scores for countries of the world

Key:

	over 0.950	very high
	0.800 – 0.949	high
	0.500 – 0.799	medium
	0.350 – 0.499	low
	under 0.350	very low
	no data	

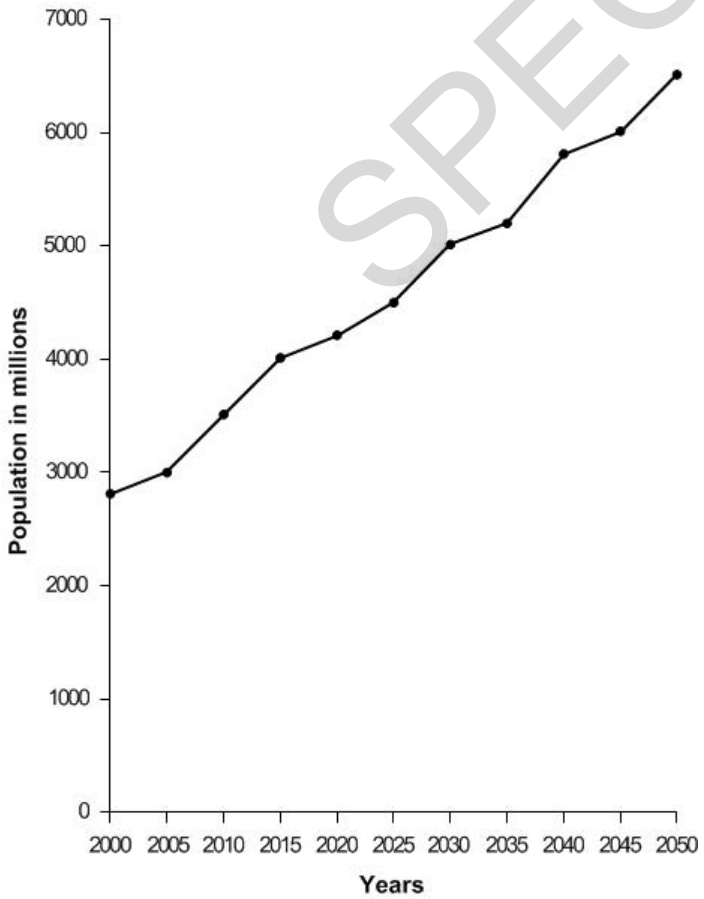

Fig. 3 – Predicted urban population change from 2000 to 2050

SPECIMEN

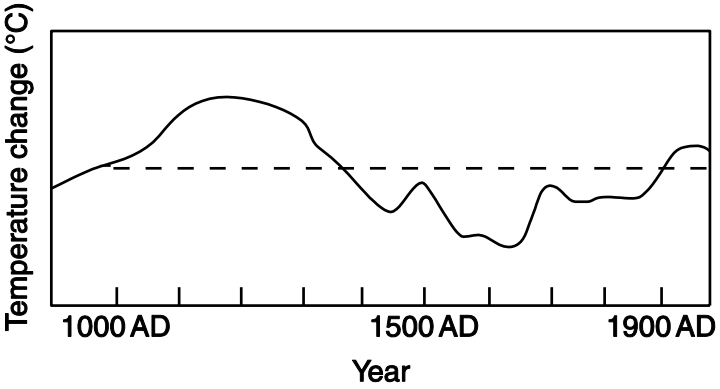

Fig. 4 – A line graph showing climate changes between the years 1000 and 1900

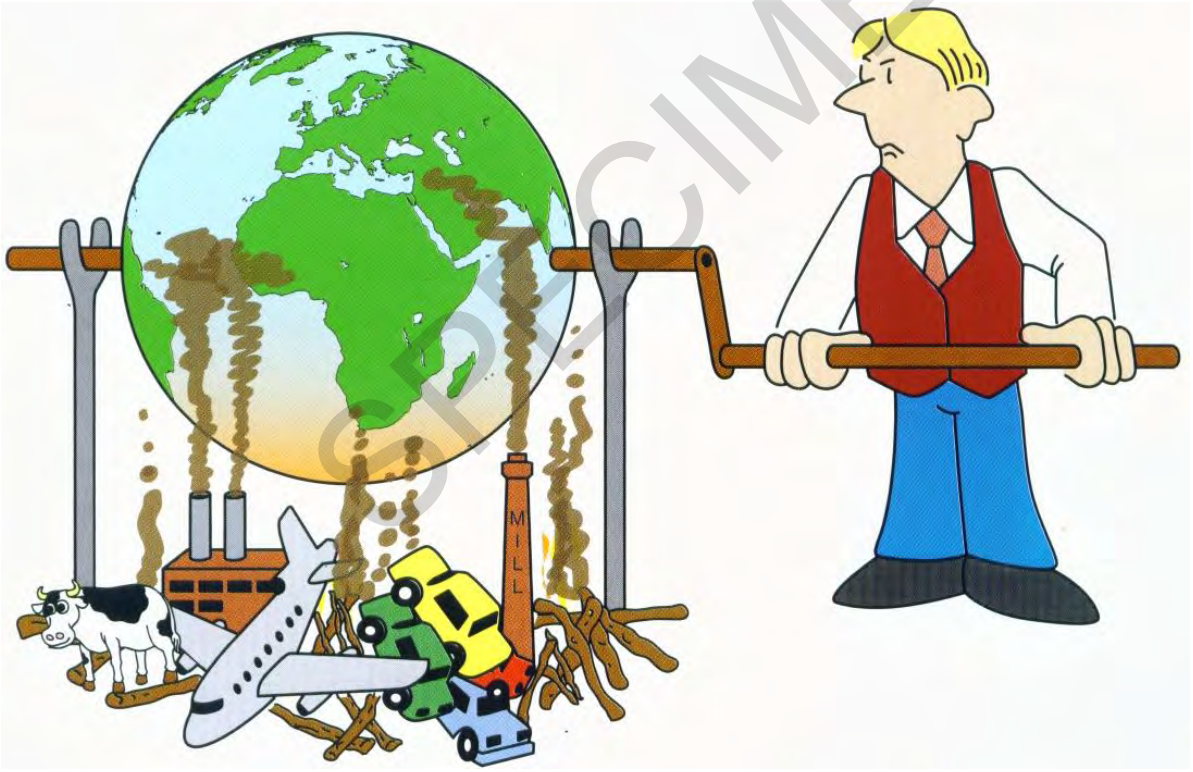

Fig. 5 – An Artist's impression of global warming

SPECIMEN

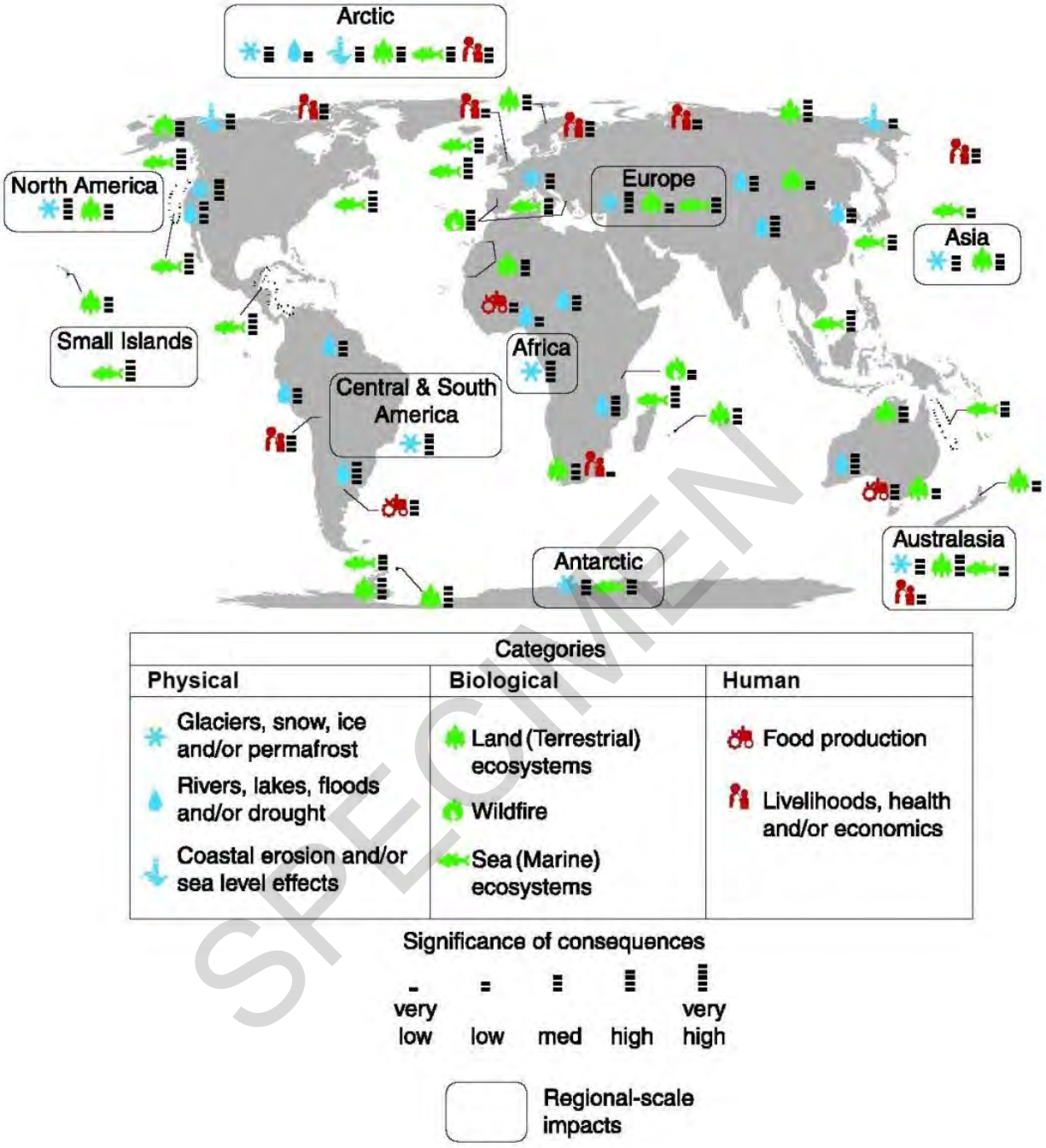

Fig. 6 – Consequences of climate change

SPECIMEN

PMT

BLANK PAGE

SPECIMEN

BLANK PAGE

SPECIMEN

Copyright Information:

Fig. 5: © 1992-2015 Andrew B. Singer, reproduced by kind permission of Andrew Singer, www.andysinger.com
Fig. 6: Permission to reproduce all copyright material has been applied for. In some cases, efforts to contact copyright-holders have been unsuccessful and OCR will be happy to rectify any omissions of acknowledgements in future papers if notified.

OCR is committed to seeking permission to reproduce all third-party content that it uses in the assessment materials. OCR has attempted to identify and contact all copyright holders whose work is used in this paper. To avoid the issue of disclosure of answer-related information to candidates, all copyright acknowledgements are reproduced in the OCR Copyright Acknowledgements booklet. This is produced for each series of examinations and is freely available to download from our public website (www.ocr.org.uk) after the live examination series.

If OCR has unwittingly failed to correctly acknowledge or clear any third-party content in this assessment material, OCR will be happy to correct its mistake at the earliest possible opportunity.

For queries or further information please contact the Copyright Team, First Floor, 9 Hills Road, Cambridge CB2 1GE.

OCR is part of the Cambridge Assessment Group; Cambridge Assessment is the brand name of University of Cambridge Local Examinations Syndicate (UCLES), which is itself a department of the University of Cambridge.